4	12	5	= 21
8	7	6	= 21
9	2	10	= 21
= 21	= 21	= 21	= 21 = 21

Magic Square

The magic square is made up of numbers arranged in such a way that the sum of each row, column, and diagonal is the same. It is called a magic sum.

Complete the missing numbers by creating magic squares.

12

5		
		8
		3

15

	1	
2		4

18

		4
7		
8		

5	12	1
	0	

© SmartKidWorld.com a + b = c

4	12	5	= 21
8	7	6	= 21
9	2	10	= 21
= 21	= 21	= 21	= 21 = 21

Magic Square

The magic square is made up of numbers arranged in such a way that the sum of each row, column, and diagonal is the same. It is called a magic sum.

Complete the missing numbers by creating magic squares.

12

5	6	1
0	4	8
7	2	3

15

6	1	8
7	5	3
2	9	4

18

3	11	4
7	6	5
8	1	9

18

5	12	1
2	6	10
11	0	7

© SmartKidWorld·com a + b = c