Addition and subtraction to 10

1.

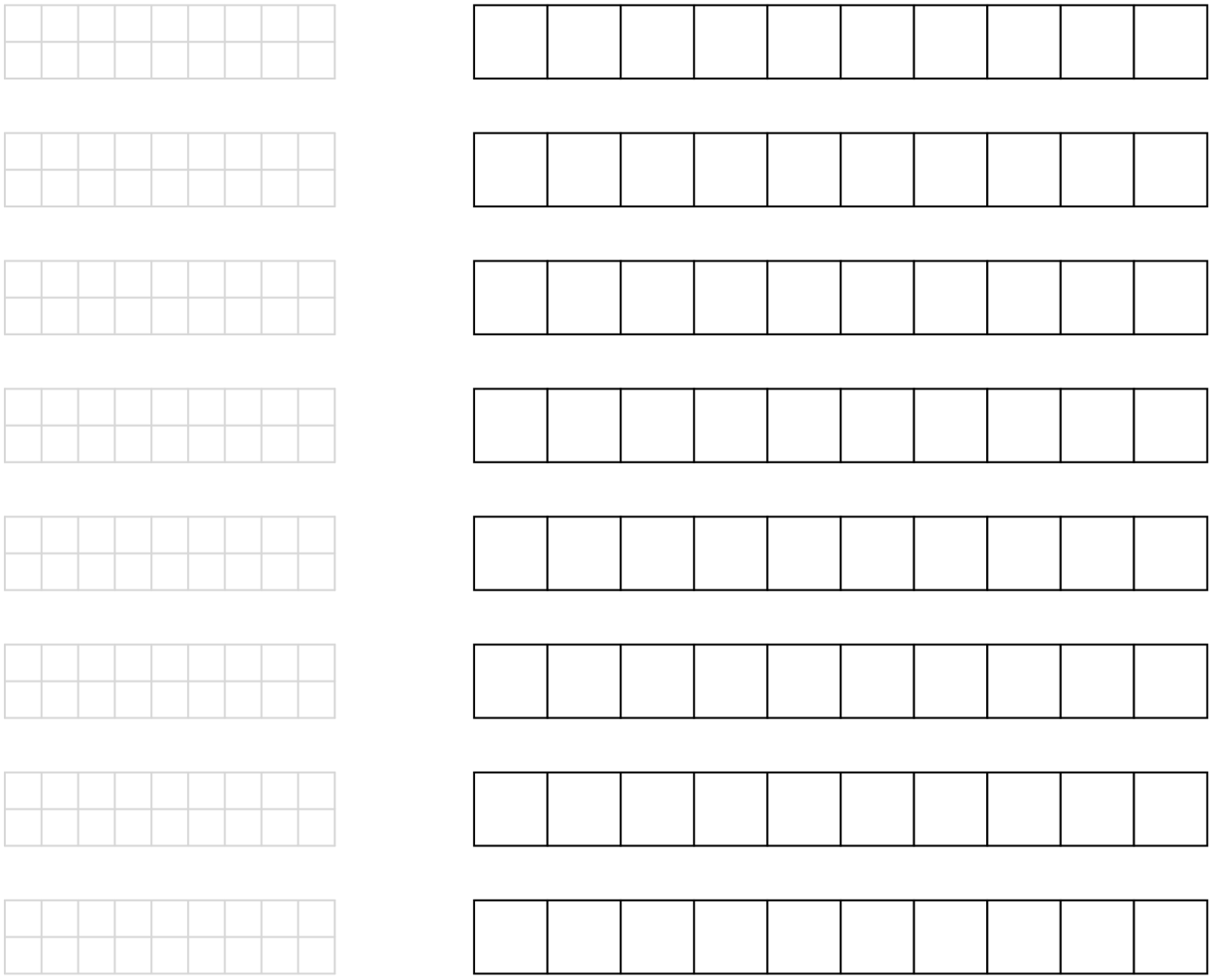

Complete math operations. Color in the appropriate number of squares. Choose a different color for each number.

2.

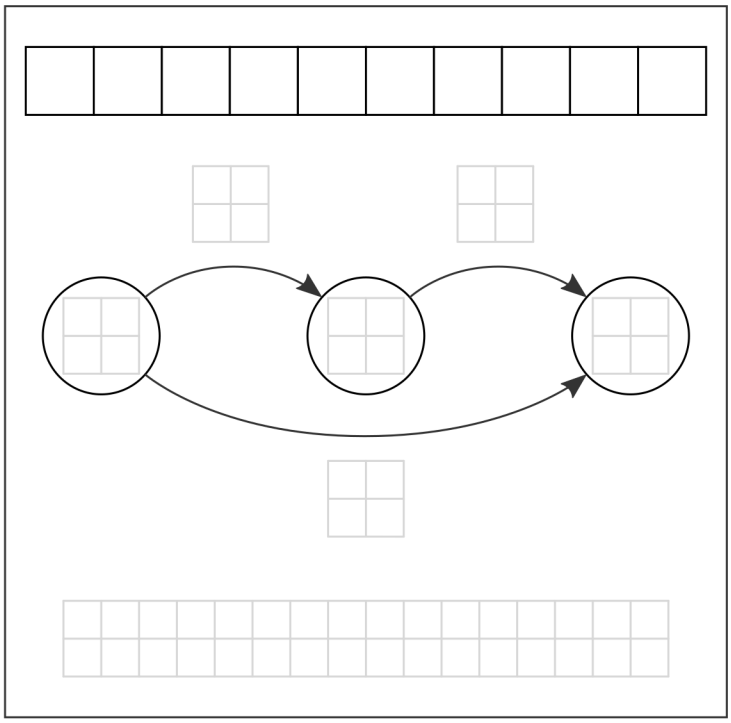

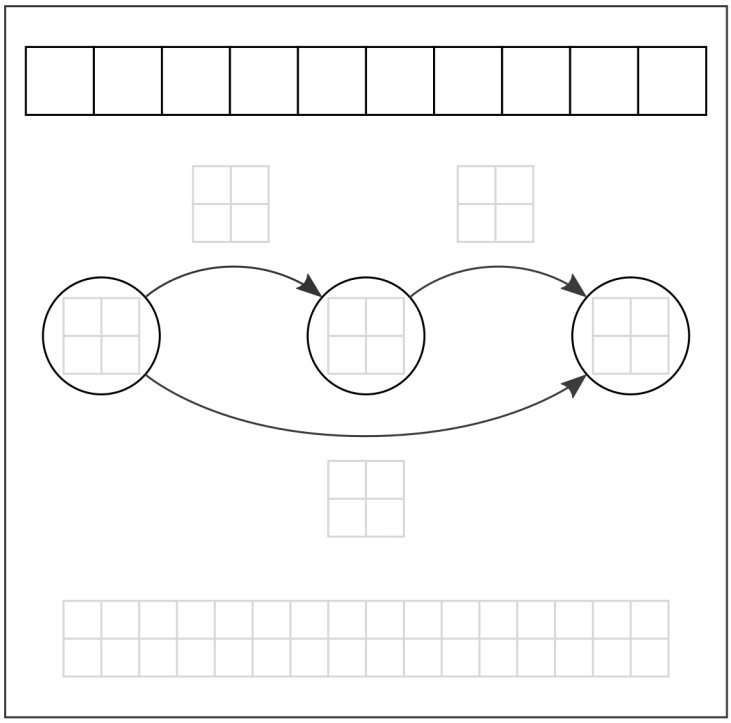

Complete the graphs.

© SmartKidWorld.com a + b = c